Bach and Forth

Activity Sheet

Name: _____ Class: _____

Continue each pattern.
Write the rule.

1. 7, 15, 23, _____ , _____ Rule: _____
2. 10, 19, 28, _____ , _____ Rule: _____
3. 25, 21, 17, _____ , _____ Rule: _____
4. 15, 18, 21, _____ , _____ Rule: _____
5. 36, 31, 26, _____ , _____ Rule: _____
6. 28, 32, 36, _____ , _____ Rule: _____

Write a pattern using the rule and the start number.
Then describe the terms in each pattern as all even, all odd, or alternating between even and odd.

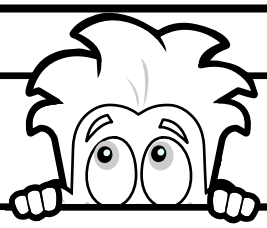

7. Rule: Add 12.
   Start number: 6
   Pattern: 6, _____ , _____ , _____ , _____

   Description: _____

8. Rule: Add 7.
   Start number: 11
   Pattern: 11, _____ , _____ , _____ , _____

   Description: _____

© Edmentum